→ Textbook 2B p88

Comparing lengths

1 Tick the longer total distance.

a)

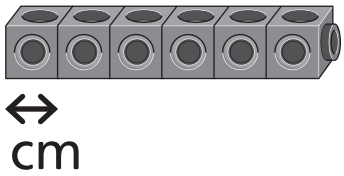

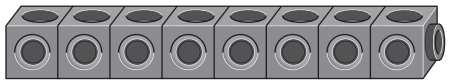

b)

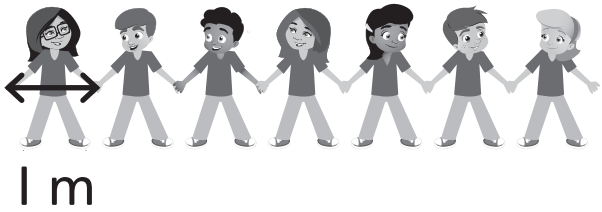

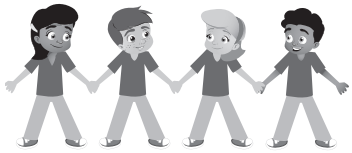

c) 45 m ☐ 44 m ☐

2

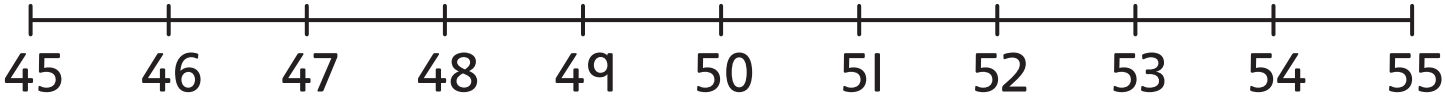

A bin is 52 cm tall. A stool is 48 cm tall.

Which is taller?

52 ◯ 48

The _____ is taller than the _____ .

© Pearson Education Ltd 2018