The Best Dress Ever Addition to 10

Add the number of things and write your answers in the boxes.

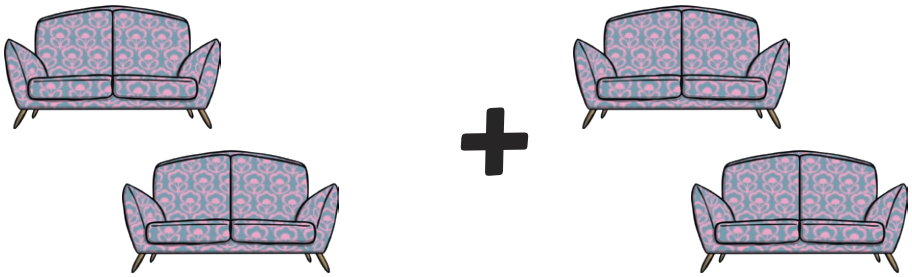

+ = ☐

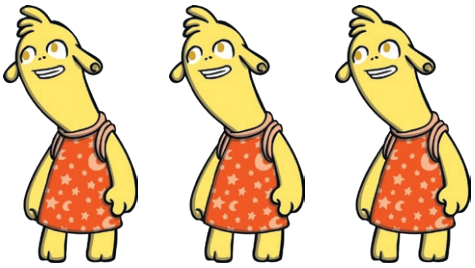

+ = ☐

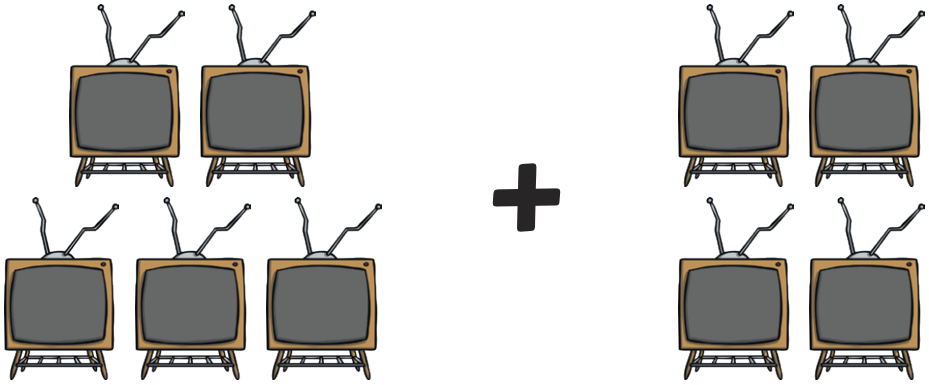

+ = ☐

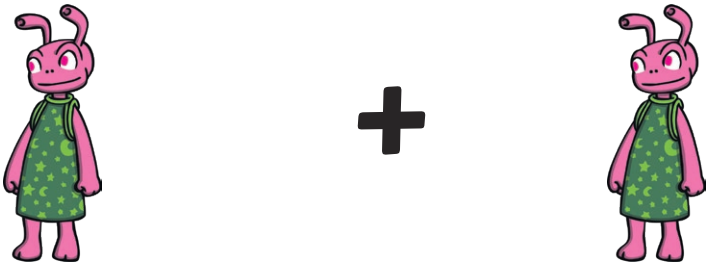

+ = ☐

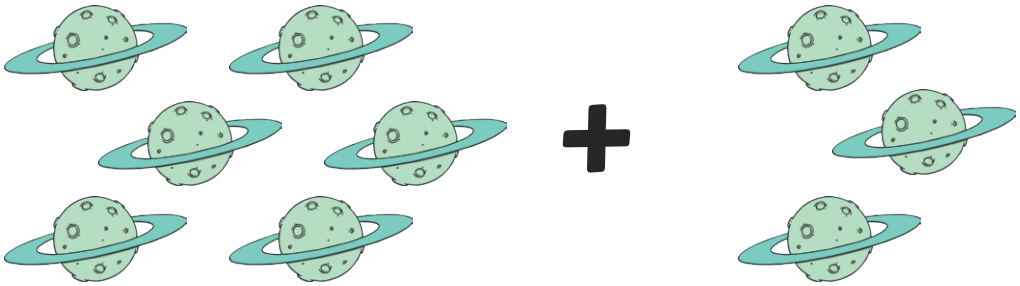

+ = ☐

twinkl ORIGINALS

Join **Book Club** to receive printed copies of Originals stories each half-term. Visit twinkl.co.uk/book-club

twinkl Quality Standard Approved

The Best Dress Ever Addition to 10

Solve the calculations and write your answers in the boxes.

4 + 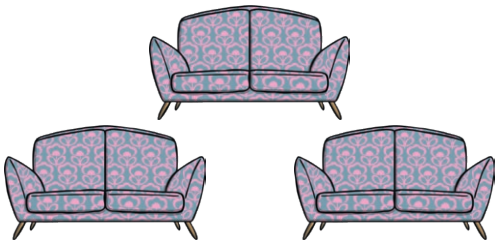 = ☐

7 + 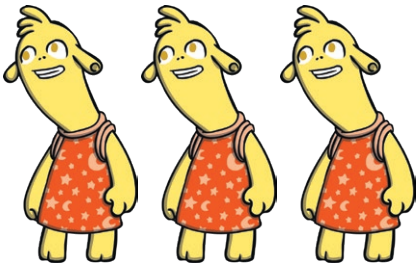 = ☐

8 + 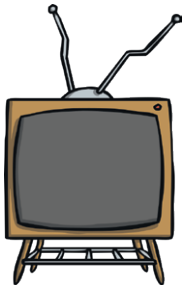 = ☐

6 + 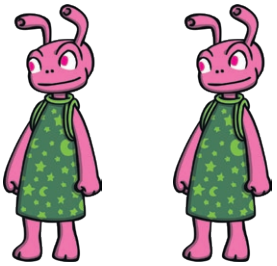 = ☐

3 + 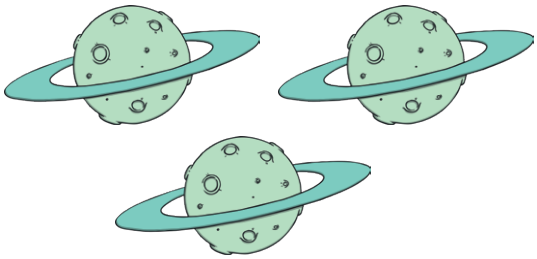 = ☐

twinkl ORIGINALS

Join **Book Club** to receive printed copies of Originals stories each half-term. Visit twinkl.co.uk/book-club

twinkl Quality Standard Approved

The Best Dress Ever Addition to 10

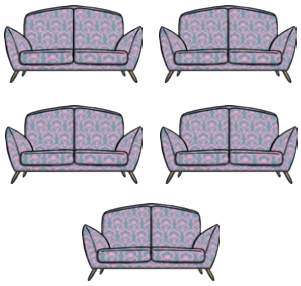

Work out the calculation and write the missing numbers in the boxes.
Then, write the number sentences on the lines below.

+ ☐ = 9

---

7 + 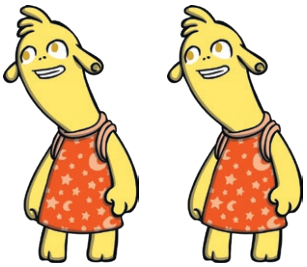 = ☐

---

6 + 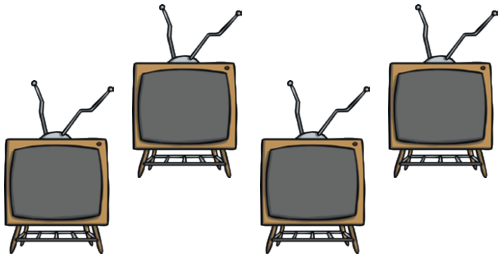 = ☐

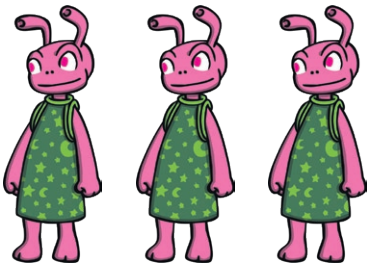 + 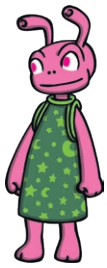 = ☐

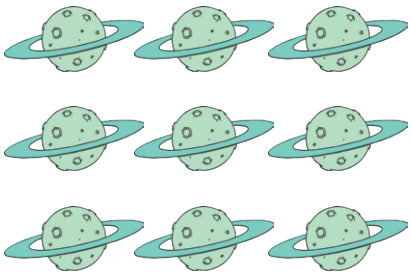 + ☐ = 10

twinkl ORIGINALS

Join **Book Club** to receive printed copies of Originals stories each half-term.
Visit twinkl.co.uk/book-club

twinkl Quality Standard Approved